QUESTIONS

Q1) Given: Anuj takes 1 day to complete a job. Bharat takes twice the time as Anuj to complete the same job. Chetan takes twice the
time as Bharat to complete that job. Dhiraj takes twice the time as Chetan to complete that job.
(A) Chetan and Dhiraj will take 8/3 days to complete the work
(B) The second fastest pair to complete the work is Anuj and Dhiraj
(C) The second slowest pair to complete the work is Bharat and Dhiraj
(D) Bharat and Dhiraj will take 4/3 days to complete the work
A. (A), (B) and (C) only
B. (A) and (D) only
C. (A) and (C) only
D. (A) only

Q2) How many ten-digit numbers can be formed using all the digits of 2435753228 such that odd digits appear only in even places?
A. 2!3!5!
B. $(5!)^2$
C. $(5!)^2/3!$
D. $(5!)^2/3!(2!)^2$

Q3) Given below are two statements
Statement I : 543_6 is equivalent to 317_8
Statement II : The last 4 bits in the binary representation of a multiple of 16 is 1000.
In light of the above statements, choose the correct answer from the options given below
A. Both Statement I and Statement II are true
B. Both Statement I and Statement II are false
C. Statement I is true but Statement II is false
D. Statement I is false but Statement II is true

Q4) During the next year, the probability that a Company A releases a mobile is 0.7. The probability that mobile is a success. given
that it is released by the Company is 0.8. The probability that a mobile is a success and released by a Company B is 0.28. A
mobile released by either Company A or Company B during the next one year is a success. Find the probability that it is released
by Company A
A. 1/3
B. 1/2
C. 2/3
D. ¾

Q5) If a is 3/2 times of b, b is 3/4th of c and d is 1/4th of c, the ratio of a and d is
A. 8:3
B. 9:1
C. 8:1
D. 9:2

Q6) Pipe X can fill a tank in 12 hours and pipe Y can empty the tank in 18 hours. Both pipes are opened at 8 am and after some time
Y is closed, and the tank is full at 10 pm on the same day. At what time was pipe Y closed?

CATKing CONNECT | ASPIRE | TRANSFORM

A. 1 pm
B. 10 am
C. 11 am
D. 12 noon

Q7) The price of an apple is twice that of an orange. The price of an orange is thrice that of a banana.If the price of an apple
increases by 10%, price of an orange increases by 30% and the price of a banana increases by 20%. Find the percentage
increase in the price of 20 apples, 20 oranges and 20 bananas.
A. 19%
B. 17%
C. 15%
D. 13%

Q8) The difference between the compound interest and simple interest for two years on a certain sum at a certain rate of interest is
Rs. 64. The compound interest for two years is Rs. 704. The principal is
A. 800
B. 1600
C. 2400
D. 3200

Q9) A vessel has 500 litres of milk. 50 litres of milk is replaced with 50 litres of water in this vessel. If this operation is repeated
another 2 more times, what is the percentage of milk in the vessel at the end?
A. 70.0
B. 72.9
C. 80.0
D. 81.0

Q10) A started a business with Rs. 50000. After three months, B joins with an investment of Rs. 60000 and A withdraws Rs. 10000
out of his capital. Three months later, B brought in Rs. 20000 more. At the end of the year, what should be the ratio in which they
A and B share the profits?
A. 22:15
B. 13:22
C. 17:22
D. 15:22

Q11) In a company there are 252 engineers, in which the ratio of the number of electronics engineers and computer engineers is 2 : 1.
The ratio of the number of electronics engineers and computer engineers becomes 1:1 after recruitment of some more
computer engineers. The average age of all the engineers is now 22 years and the average age of the computer engineers is 2
years less than the average age of electronics engineers.
(A) The average age (in years) of electronics engineers is 21
(B) The average age (in years) of computer engineers is 21
(C) The average age (in years) of electronics engineers is 23

CATKing
CONNECT | ASPIRE | TRANSFORM

(D) The average age (in years) of electronics engineers is 25
(E) The average age (in years) of computer engineers is 23
Choose the correct answer from the options given below:
A. (A) and (E)only
B. (B) and (C) only
C. (D) and (E) only
D. (E) only

Q12) In triangle PQR. PS is perpendicular to QR and S divides QR in the ratio of 3 : 1 internally. If PQ=21 and PR =9,find QR.
A. $18\sqrt{5}$
B. 16
C. 15
D. $12\sqrt{5}$

Q13) In a 1000 metre race, Rahul reaches the finishing line 5 seconds before than Raj and beats Raj by 50 metre. What is Rahul's
speed (in m/s)?
A. 11(9/19)
B. 9(9/19)
C. 10(10/19)
D. 9(10/19)

Q14) A shopkeeper claims to sell rice at cost price. He uses a false weight with the intention of selling rice at 25% profit. After selling
Rice to a customer, he realizes that the customer has paid 10% less than what he should have paid. What is the actual profit
percentage made by the shopkeeper?
A. 6.25%
B. 10%
C. 12.5%
D. 15%

CATKing
CONNECT | ASPIRE | TRANSFORM

Q15) Meera and Sarika attempted to solve a quadratic equation in x. Sarika made a mistake in reading the coefficient of x and
obtained the roots as 12 and 16. Meera made a mistake in reading the constant term of the equation. She obtained the roots as-
22 and - 6. The corrects root(s) is (are) :
(A) -16
(B) -12
(C) 12
(D) 16
Choose the correct answer from the options given below:
A. (A) and (B) only
B. (A) and (C) only
C. (C) and (D) only
D. (B) and (D) only

Q16)

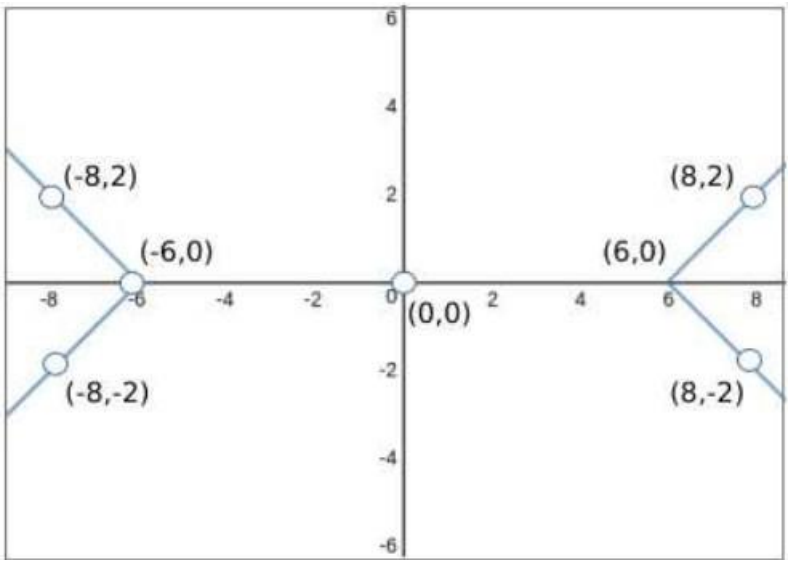

Which of the following equations best describes the graph given below?

A. lx+yl – lx-yl = 6
B. lx-yl + lx+yl = 10
C. lxl – lyl = 6
D. lx+yl – lx-yl = 0

Q17) In a company, the average salary of the boys is Rs. 50000. The average salary of all the employees is Rs. 48000. There are 80
boys in the company and the average salary of the girl is Rs. 40000. What is the number of girls working in the company?
A. 12
B. 15
C. 20
D. 24

Q18) A roller is 4m long and has a diameter of 0.7m. It takes exactly 2000 rotations of the roller to level a road. If the cost of using the
roller is Rs.4 per square metres, then the total cost of levelling the road is :
Assume, π= 22/7
A. Rs.17600
B. Rs.35200
C. Rs.70400
D. Rs.140800

Q19) The ratio of the value of exports between the total exports of USA and Japan to the total exports of Australia and France is
A. 5:9
B. 9:5
C. 11:5
D. 5:11

Q20) What is number of countries whose exports are more than the average exports per country? (Assume'Others' as a single
country)
A. 4
B. 5

CATKing
CONNECT | ASPIRE | TRANSFORM

C. 6
D. 7

Q21) By how much does the value of the exports of Japan exceed that of Australia?
A. $ 10800 billion
B. $ 21600 billion
C. $ 38880 billion
D. $ 49680 billion

Q22) What is value of total exports of USA and France as a percentage of the total exports of Japan, China, Russia and Hongkong?
A. 64.9764
B. 65.5764
C. 66.1574
D. 66.1764

Q23) The minimum value of 3(6+x)(x+12)/2(4+x) , Where is
A. 18
B. 27
C. 36
D. 45

Q24) Let g(x) + g(1/x) = 1 + 3x. Find the value of g(3).
A. -4
B. -1/2
C. 1/2
D. 3

Q25) Find the sum of the following series (with infinite terms)
$2\sqrt{2}$, $4/\sqrt{3}$, $4\sqrt{2}/3$, …..
A. $2\sqrt{3}(\sqrt{3}+\sqrt{2})$
B. $2\sqrt{3}(\sqrt{3}-\sqrt{2})$
C. $2\sqrt{6}(\sqrt{3}+\sqrt{2})$
D. $2\sqrt{6}(\sqrt{3}-\sqrt{2})$

Q26) In a certain language
ABCD is coded as CABF
FGHI is coded as HFGK
UVWkX is coded as WUVZ
How is KLMN coded?
A. KLMP
B. MKLP
C. MNOP
D. MNPO

Q27) If A # Bis the mother of A
A $ B means A is the father of B
A % B means A is sister of B
A * B means A is the son of B
A @ B means A is brother of B and

CATKing
CONNECT | ASPIRE | TRANSFORM

A ! B means A is the daughter of B
In the expression P$Q#R@S, how is R related to P?
A. Grandson
B. Great Grandson
C. Son
D. Daughter

Q28) Find the next character sequence in the series
FAC, ICF, LEI, OGL, RIO....
A. UNR
B. ULS
C. TKR
D. UKR

Q29) The question below consists of a main statement followed by four options. Select the one that logically follows the main
statement
The slip fielder can catch a ball, only if the batsman is brought to the front foot and he tries to hit the ball
A. The batsman is brought to the front foot. hence the slip fielder cannot catch the ball
B. The batsman did not try to hit the ball. hence the slip fielder cannot catch the ball
C. The fielder caught the ball, means that the batsman was brought to the front foot and he did not try to hit the ball
D. All the above

Q30) In the following questions find out the alternative which will replace the question mark.
CHICKEN : CHICK :: PIG: ?
A. Lamb
B. Piglet
C. Foal
D. Cub

CATKing
CONNECT | ASPIRE | TRANSFORM

Q31) Find the next number in the series
210, 195, 175, 150,120, ...?
A. 85
B. 95
C. 80
D. 100

Q32) P,Q, R, S, T, U, V, W are sitting in a row facing north
(A) P is fourth to right of T
(B) S is fourth to the left of Q
(C) R and U, which are both at the ends are neighbours of Q and T respectively
(D) W is immediate left of P and P is neighbour of Q
Who are the immediate neighbours of W?
A. Q and V
B. V and R
C. V and P
D. U and P

Q33) P,Q, R, S, T, U, V and W are sitting round the circle and are facing the centre: P is second to the right of T who is the neighbour of
R and V. S is not the neighbour of P. V is the neighbour of U. Q is not between S and W. W is not between U and S. U is the
right of S.
Who is sitting adjacent to V?
A. U and T
B. U and R
C. T and P
D. W and P

Q34) Three out of four are alike in a particular pattern and hence form a group. Find which does not belong to the group
2835, 5671, 8505, 11344
A. 8505
B. 5671
C. 11344
D. 2835

Q35) Below two pairs of numbers are given. But one numberin the second pair is missing. Identify the relationship between the two
numbers in first pair and find the second number of the second pair such that it follows the same relationship as that of first
pair.
7 : 77 :: 14:.....
A. 196
B. 252
C. 98
D. 232

Q36) How many pages of the book Ram read on Monday. The book was read completely by Tuesday.
Statement I: Ram read last 30 pages of the book on Tuesday
Statement II: The book has 600 pages out of which half were read by Ram before Monday
In light of the above statements. choose the most appropriate answer from the options given below
A. Data in Statement I alone is sufficient to find the answer
B. Data in Statement II is sufficient enough to find answer
C. Data in Statements I and II together is not sufficient to find the answer
D. Data in both the Statements is sufficient to find the answer

Q37) Find the missing Letter / number
B2CD, DE3F.....H5Id, J6KL
A. D3GH
B. G3HI
C. FGH4
D. FG4H

Q38) In a certain code language. if the word RESERVE is coded as GXTGUGT,then how is the word PRESENT coded in that language
A. VPGUGTR

CATKing
CONNECT | ASPIRE | TRANSFORM

B. VPUGGTR
C. VPGUTGR
D. RGTUGPV

Q39) In a certain code language, if REPTILE is coded as 49 and SNAKE is coded as 25, then how is CROCODILE coded in that
language.
A. 64
B. 36
C. 81
D. 100

Q40) A number-arrangement machine, when given an input string of numbers, arranges them following a particular pattern. The
following is the illustration of an input and its arrangement.

Input:	3	4	9	7	6	11
Step I	9	16	81	49	36	121
Step II	12	20	90	56	42	132
Step III	17	25	95	61	47	137
Step IV	15	23	93	59	45	135

As per the rules followed in the above steps, find the appropriate answer
If 159 is one of the numbers in Step IV, which of the following can be input number?
A. 13
B. 10
C. 12
D. 22

Q41) Find the next number in the series
7, 9. 14, 27, 28,81, ?
A. 62
B. 84
C. 65
D. 56

Q42) The question below consists of a main statement followed by four options. Select the one that logically follows the main
statement
If I drive a car, then it is a BMW or a Skoda.
A. I am driving a car. means that it is a BMW or a Skoda
B. The car is neither BMW noraSkoda. hence I do not drive a car.
C. I drive a car but it is not a Skoda, meansit is a BMW
D. All the above

Q43) If in a certain language, ITNIETAM is the code for INTIMATE, which word has the code TREVNIETARBI?
A. INVRETIBRATE
B. INVERTIBRATE
C. INVERTIBRETA
D. INVERTIBARTE

CATKing
CONNECT | ASPIRE | TRANSFORM

Q44) A number -arrangement machine, when given an input string of numbers, arranges them following a particular pattern. The
following is the illustration of an input and its arrangement.

Input:	3	4	9	7	6	11
Step I	9	16	81	49	36	121
Step II	12	20	90	56	42	132
Step III	17	25	95	61	47	137
Step IV	15	23	93	59	45	135

What is the input if the following is the arrangement of Step IV?
9, 75, 113, 213, 33, 5
A. 2, 10, 8, 14, 5, 3
B. 2, 10, 8, 13, 5, 1
C. 2, 8, 10, 14, 5, 1
D. 3, 8, 9, 13, 5, 1

Q45) Among the six persons P, Q, R. S, T, U. each is having different weights
P is heavier than 3 persons. R is lighter than T
S is lighter than only Q
R is not the lightest
Who is lighter and heavier than P respectively?
A. T and S
B. R and S
C. S and R
D. T and Q

Q46) The question below consists of a main statement followed by four options. Select the one that logically follows the main
statement.
"Whenever I go shopping. I end up spending more'
A. I went for shopping means I end up spendingless
B. I did not go for shopping: implies I did not spend more
C. I did not spend more, means I did not go for shopping
D. Both (1) and (2)

Q47) In a certain code language BCG is coded as EFJ. How is the word FALSE coded?
A. IJKLM
B. JEPWI
C. IDOVH
D. IDOWJ

Q48) The question below consists of a main statement followed by two statements. Select the one that logically follows the main
statement
"Private property. trespassers will be prosecuted" - A notice on a plotof land.Given below are two statements
Statement I: The passer-by may read the notice and may not trespass.
Statement II: The people are scared of prosecution
In light of the above statements, choose the most appropriate answer from the options given below:

CATKing CONNECT | ASPIRE | TRANSFORM

A. Only Statement I is implicit
B. Only StatementII is implicit
C. Both Statements I and II are implicit
D. Neither I nor II are implicit

Q49) The question below consists of a main statement followed by four options. Select the one that logically follows the main
statement
Unless I score well, I will not get selected
A. I was not selected, means I did not score well
B. I am selected, implies I scored well
C. I did not score well. means I will not be selected
D. Both (2) and (3)

Q50) A number -arrangement machine, when given an input string of numbers, arranges them following a particular pattern. The
following is the illustration of an input and its arrangement.

Input:	3	4	9	7	6	11
Step I	9	16	81	49	36	121
Step II	12	20	90	56	42	132
Step III	17	25	95	61	47	137
Step IV	15	23	93	59	45	135

As per the rules followed in the above steps, find the appropriate answer
Which is the fifth number from the left end in step III of the following input?
6, 2, 14, 17, 8, 13
A. 64
B. 72
C. 75
D. 7

CATKing
CONNECT | ASPIRE | TRANSFORM

Instructions [51 - 52]
Read the Passage below and answer the question that follows:
Human beings are connected at the level of feeling and emotion: in such a degree that there is practically a subterranean network of the
psyche in which some encounters are damaging, some nourishing. This emotional exchange is typically at a subtle. almost
imperceptible level. The way a colleague says ‘thank you’ can leave one feeling ignored, resented or genuinely welcomed and
appreciated. We catch feelings from one another as though they were some kind of social virus. Every space is full of emotional signals
and every time people connect, they transmit and receive those signals. These emotional encounters have an effect on all the people in
that particular circle. Those who are socially skillful can control these emotional messages. A civil and polite society is able to regulate
and control these emotional relationships in less damaging ways. The Emotional Quotient of a society is the sum total of the emotional
intelligence of its citizens. When we compliment others for being considerate, we are actually acknowledging their emotional
intelligence. The company of such people is a relaxing experience and they are a valuable

and enriching presence in any society.
Whether we like it or not, we are all interdependent in terms of our feelings and emotions and our emotional intelligence form the
framework of society

Q51) The author feels that when we meet people some meetings can be
A. Happy
B. Enriching
C. Troublesome
D. Sad

Q52) The company of what kind of people is relaxing?
A. Emotional people
B. Considerate people
C. Emotionally intelligent people
D. Emotionally calm people

Q53) Fill in the blank
Either my uncle or my aunt ———————————— coming to the party
A. is
B. are
C. would
D. aren't

Q54) Fill in the blank
The cat is wagging ——————- tail
A. its
B. it's
C. it is
D. its'

CATKing
CONNECT | ASPIRE | TRANSFORM

Q55) Please select the sentence that makes the accurate use of the word 'diffuse':
A. He was modest and diffuse about his own success
B. The problem is how to diffuse power without creating anarchy.
C. Technologies diffuse rapidly.
D. The moon was fuller than the night before, but the light was diffused by cloud.

Q56) Pick out the correct sentence:
A. Write in ink.
B. The student uses a lots of inks.
C. This is a ink pen
D. Have your ink finished?

Q57) 'Raghav read the novel in one day' means the same as
A. One day, Raghav read a novel
B. Raghav reads the novel.
C. The novel was read by Raghav in one day.
D. One day Raghav reads the novel.

Q58) Fill in the blank.
When I visited them, she ———————————— working for six months.

A. had been
B. was
C. has been
D. were now

Q59) Pick out the correct sentence:
A. He has two brother in law
B. He has two brother in laws
C. He has two brothers in laws
D. He has two brothers in law

Q60) Fill in the blank
You must check the petrol_____regular intervals.
A. in
B. with
C. at
D. within

Q61) Read the passage and answer the question that follows:
In tough times or in times of a crisis, the democratic nation often becomes an authoritarian one. During ordinary times, nobody
thinks about the political system. People just vote for those who make promises and try to keep them. As long as the country is
secure and there is reasonable development, no one is bothered about the leaders and the policies. But, if there is some kind of
aggressive revolution or a shortage of basic supplies or a lot of unemployed citizens, the leadership comes under question.
Which one of the following statements best describes the central idea of the passage above:
A. if there is an economic collapse, democracy gets strengthened
B. People are least concerned with economic policies,if their life is not affected.
C. The communist governments were functioning without any popular support.
D. Citizens are one with the government in ensuring law and order when sections of the society revolt

Instructions [62 - 64]
Read the passage and answer the question that follows:
The human body is nothing but a set of chemical reactions in some form or the other. The religious scriptures believe that man was
made out of the image of the creator of the universe. Does this mean that Oxygen was pumped into the human body and carbon dioxide
pumped out to create this being? Is life just the process of oxygenation and decarburization? If the human body is managed by these
two processes, then we can safely believe that life came into existence due to these chemical reactions. The highly complex chemicals
compounds present in the human body are not evident in lower animals or plants. These substances were born because of the
synthesis of other smaller molecules.
A large number of recognized chemicals has been observed and provedto be involved in the transmission of impulses from one tissue
or cell to another. Some examples of such chemicals are adrenaline, dopamine, acetylcholine, endorphins and encephalin. The increase

CATKing CONNECT | ASPIRE | TRANSFORM

or decrease of any one of these chemicals, interferes with the normal functioning of cells and tissues. This creates diseases in the body,
and the restoration of their supply cures the diseases. The deficiency of acetylcholine leads to Alzheimer's disease, while a decrease in
dopamine leads to Parkinson's disease and its increase causes schizophrenia, a mental disorder. Endorphins and encephalon work like
a drug to produce sensations like pleasure and reduce pain. In depressed persons, lower levels of serotonin and adrenaline are
observed. Exercise and meditation help release endorphins in order to produce a scene of calmness and pleasure. As for love, the brain
releases a chemical substance called phenyl ethylene which acts like an amphetamineto increase mental alertness and physical energy.
People with low levels of these chemicals develop a craving for foods such as chocolates, which are rich in such compounds.

Q62) Which one of the words given below can be used in place of 'a mental disorder' as used in the passage?
A. Sickness
B. Derangement
C. Disease
D. Schizophrenia

Q63) Which one of these words is the right synonym for 'synthesis' as used in the passage:
A. Reaction
B. Fusion
C. Collaboration
D. Union

Q64) Which one of the words given below is the right antonym for 'alertness' as used in the passage?
A. Heedlessness
B. Consciousness
C. Adeptness
D. Ineptness

Q65) Select the ONE sentence that makes correct use of the idiom 'once in a blue moon':
A. I go to school every day, once in a blue moon
B. She is lucky, she misses school only once in a blue moon.
C. Sunday comes once in a blue moon.
D. Indian festivals are celebrated once in a blue moon.

Q66) Choose the sentence that uses the word 'apprise' correctly:
A. The problem is obviously one of deciding how to apprise the evidence presented here.
B. They should have taken the timeto apprise the changing political scenario
C. Let's apprise the advantages of air travel.
D. The assistant will apprise the director of the situation.

Q67) I doubt if I_____resisted the temptation
A. would have
B. should have

CATKing
CONNECT | ASPIRE | TRANSFORM

C. could have
D. will have

Q68) Before we went hiking, we spent many hours ———————— over the maps
A. pouring
B. sitting
C. poring
D. pouting

Q69) The British government ———————— terrified of offending —--————— ally in Washington
A. are, its
B. is, their
C. is, our
D. is, its

Q70) We went ———————— the house.
Select the word that best fits the above incomplete sentence and completes it:
A. passed
B. past
C. paste
D. pass

Q71) The different forms to fill for a driving license are _____
Select the idiom that best fits the above incomplete sentence and completes it:
A. a pain in the neck
B. a flash in the pan
C. the last laugh
D. a slap in the face

Q72) There was a ———————————— possibility that war would be declared soon.
Select the word that best fits the above incomplete sentence and completes it:
A. Probable
B. Distinct
C. Dubious
D. Distinctive

Q73) All the sentences below use the preposition 'since'.
Select the sentence that makes correct use of it:
A. They have been waiting here since four hours
B. I have lived in this house since most of my life.
C. The family has been abroad since 1998.
D. She worked in the college since 1996 to 2001

Q74) The fiery young politician ———————————— a spell on his audience
A. threw
B. put
C. cast
D. hurled

Q75) We got back to the hotel_____the stroke of midnight.

CATKing CONNECT | ASPIRE | TRANSFORM

A. at
B. with
C. up
D. in

Q76) Which of the following copper alloys is used for the manufacture of springs and suspension filaments in electrical instruments?
A. Bronze
B. Aluminium bronze
C. German silver
D. Phosphorus bronze

Q77) Who translated the book 'The Story of My Experiments with Truth' written by M.K. Gandhi from Gujarati to English?
A. Mahadev Desai
B. J.B. Kripalani
C. Mohanlal Pandya
D. Vinoba Bhave

Q78) In contrast to what was previously recognized by Nepal, the height of Mt. Everest has now been foundto be higher by how many
centimetres?
A. 85 cms
B. 84 cms
C. 86 cms
D. 88 cms

Q79) Article 371A of the Constitution of India provides special privileges to which one of the following state?
A. Nagaland
B. Mizoram
C. Sikkim
D. Manipur

CATKing
CONNECT | ASPIRE | TRANSFORM

Q80) Which of the following indigenous sports has not been included in Khelo India Youth Games 2021?
A. Kalaripayattu
B. Gatka
C. Thang-Ta
D. Vallamkali

Q81) India announced a Grant of USD 15 million for promoting Buddhist ties with which of the following country?
A. Nepal
B. Sri Lanka
C. Bangladesh
D. Vietnam

Q82) What is the name of the Mental Health Rehabilitation Helpline, to be launched by the Social Justice Ministry?
A. Asha

B. Empower
C. Mind Tree
D. Kiran

Q83) What is the name of the Mental Health Rehabilitation Helpline, to be launched by the Social Justice Ministry?
A. Asha
B. Empower
C. Mind Tree
D. Kiran

Q84) Who among the following has won the maximum number of gold medals at a single Olympics games in the history of Olympics?
A. Michael Phelps
B. James Connelly
C. Mark Spitz
D. Abebe Bikila

Q85) Who among the following is the fastest Asian to cycle the globe?
A. Vedangi Kulkarni
B. Xu Yukun
C. Miho Yoshikawa
D. Rameshwori Devi

Q86) The world's first Yoga University outside India — 'Vivekananda Yoga University' was launched on 23"4 June 2020 in which city?
A. New York
B. London
C. Berlin
D. Los Angeles

Q87) Ross Island in Andaman and Nicobar group of islands has been recently renamed as?
A. Shaheed dweep
B. Swaraj dweep
C. Netaji Subhas Chandra Bose Island
D. Atal Island

Q88) Who among the following has been given the power by the Constitution of India to "Impose Reasonable Restrictions" on the
fundamental rights?
A. President
B. Parliament
C. Supreme Court
D. Both Parliament and Supreme Court

Q89) State Financial Corporations mainly give assistance to develop which of the following?
A. Small and medium scale industries
B. Agricultural farms
C. Cotton industry
D. Large scale industries

CATKing
CONNECT | ASPIRE | TRANSFORM

Q90) Which Indian state has approved to rename caste-based settlements?
A. Tamil Nadu
B. Andhra Pradesh
C. Karnataka
D. Maharashtra

Q91) Indonesia has released special commemorative stamp on theme of Ramayana to mark 70th anniversary of establishment of its
diplomatic ties with India. Which scene of Ramayana has been depicted on the stamp?
A. Ram, Sita and Laxman return to Ayodhya after 14 years
B. Sita's Swayamwar
C. Jatayu fights to save Sita
D. Hanuman carries the mountain with Sanjeevani booti

Q92) Consider the following statements about a classical dance form
(A) Tribhanga is a special feature of this dance.
(B) The torso movement is very important and is a unique feature of this dance.
(C) Many of today's Gurus of this style belong to the Gotipua tradition.
Identify the classical dance form using the above clues.
A. Kuchipudi
B. Odissi
C. Sattriya
D. Kathakali

Q93) If the Balance of Payment of a country is adverse, then which institution will help that country?
A. World Bank
B. World Trade Organization
C. International Monetary Fund
D. Asian Development Bank

CATKing
CONNECT | ASPIRE | TRANSFORM

Q94) Which country has decided to re-introduce tax on big Digital firms like Facebook, Amazon, Google?
A. India
B. France
C. Germany
D. China

Q95) Which author and natural historian has been confered with Indira Gandhi Peace Prize 2019?
A. Steve Backshall
B. David Attenborough
C. Terri Irwin
D. Chris Packham

Q96) Which of the following kinds of cells in the human blood have the longest life span?
A. Basophil
B. Erythrocyte
C. Neutrophil
D. Platelets

Q97) Which of the following organization has decided to formulate Digital Payment Index?
A. Niti Aayog
B. RBI
C. NPCI
D. SBI

Q98) Which of the following indicators are parts of the Inclusive Development Index?
(A) Living Standards
(B) Environmental Sustainability
(C) Protection of Future Generations from Further Indebtedness
(D) Financial Inclusion
A. (A), (B) and (C)
B. (A), (C) and (D)
C. (B), (C) and (D)
D. (A), (B) and (D)

Q99) India has begun discussions with which of the following countries on launching trilateral Supply Chain Resilience Initiative
(SCRD to reduce dependency on China, necessitated by Beijing's aggressive political and military behaviour?
A. Sri Lanka and Japan
B. Japan and South Korea
C. Japan and Australia
D. New Zealand and Australia

Q100) Assertion (A): The Buland Darwaza at Fatehpur Sikri was built by Akbar in 1602.
Reason (R): He wanted to commemorate his conquest of Gujarat.
A. Both A and R are true and is the correct explanation of A
B. Both A and R are true but R is not a correct explanation of A
C. Ais true but is false
D. Ais false but R is true

CATKing
CONNECT | ASPIRE | TRANSFORM

Q101) What is the title of the Authorised Biography of J.R.D. TATA?
A. My Times: An Autobiography
B. Beyond the Last Blue Mountain
C. Ace Against Odds
D. Wings of Fire

Q102) The process of gathering information about market or socio-economic trends is called
A. Need for achievement
B. Tenacity
C. Neuroticism
D. Environmental Scanning

Q103) India’s first live Payments Bank was launched by
A. Aditya Birla Idea
B. Cholamandalam
C. Bharti Airtel
D. Paytm

Q104) Which one of the following Ministry publishes the Economic Survey of India?
A. Ministry of Finance
B. Ministry of External Affairs
C. Ministry of Commerce and Industry
D. Ministry of Statistics and Programme Implementation

Q105) Which city is ranked as one of the world's five fastest growing startup cities?
A. Cochin
B. Ahmedabad
C. Bangalore
D. Nagpur

Q106) Which country is No 1 in ease of doing business from last four years from 2017?
A. Canada
B. Norway
C. United States
D. New Zealand

Instructions [107 - 115]
After reading the passage given below, choose the best answer to each question that follows:
In contrast to traditional analyses of minority business, the sociological analysis contends that minority business ownership is a group-
level phenomenon, in that it is largely dependent upon social-group resources for its development. Specifically. this analysis indicates
that support networksplay critical role in starting and maintaining minority business enterprises by providing owners with a range of
assistance, from the informal encouragementof family members and friends to dependable sources of labor andclientele from the
owner's ethnic group. Suchself-help networks, which encourage and support ethnic minority entrepreneurs, consist of "primary"
institutions, those closest to the individual in shaping his or her behavior and beliefs. They are characterized by the face-to-face
association and cooperation of persons united by ties of mutual concern. They form an intermediate social level between the individual
and larger "secondary"institutions based on impersonal relationships. Primary institutions comprising the support network include
kinship, peer. and neighborhood or community subgroups. A major function of self-help networks is financial support. Most scholars
agree that minority business owners have dependedprimarily on family funds and ethnic community resources for investmentcapital.
Personal savings have been accumulated, often through frugal living habits that require sacrifices by the entire family and are thus a
product of long-term family financial behavior. Additional loans andgifts from relatives, forthcoming because of group obligation rather
than narrow investment calculation, have supplemented personal savings. Individual entrepreneurs do not necessarily rely on their kin
because they cannot obtain financial backing from commercial resources. They may actually avoid banks because they assume that
commercial institutions either cannot comprehend the special needs of minority enterprise or charge unreasonably high interest rates.

CATKing CONNECT | ASPIRE | TRANSFORM

Within the larger ethnic community, rotating credit associations have been usedto raise capital. These associations are informal clubs
of friends and other trusted members of the ethnic group who make regular contributions to a fund that is given to each contributor in
rotation. One author estimates that 40 percent of New York Chinatown firms established during 1900-1950 utilized such associations
as their initial source of capital. However, recent immigrants andthird or fourth generationsof older groups now employrotating credit
associations only occasionally to raise investment funds. Some groups, like Black Americans, found other means of financial support for
their entrepreneurial efforts. The first Black-operated banks were created in the late nineteenth century as depositories for dues)
collected from fraternal or lodge groups. which themselves had sprung from Black churches. Black banks made limited investments in
other Black enterprises. Irish immigrants in American cities organized many building and loan associations to provide capital for home
construction and purchase. They, in turn, provided work for many Irish home-building contractor firms. Other ethnic and minority groups
followed similar practices in founding ethnic-directed financial institutions. (The passage taken from Book/News/Opensource)

Q107) According to the passage, once a minority-owned business is established, self-help networks contribute which of the following
to that business?
A. Information regarding possible expansion of the business into nearby communities
B. Encouragement of a business climate that is nearly free of direct competition
C. Opportunities for the business owner to reinvest profits in other minority-owned businesses
D. Contact with people who are likely to be customers of the new business

Q108) The passage best supports which of the following statements?
A. A minority entrepreneur who had no assistance from family members would not be able to start a business
B. Self-help networks have been effective in helping entrepreneurs primarily in the last 50 years
C. Minority groups have developed a range of alternatives to standard financing of business ventures
D. Successful minority-owned businesses succeed primarily because of the personal strengths of their founders

Q109) The passage claims that small-scale individual entrepreneurs
A. Actually avoid banks because they assume that commercial institutions charge unreasonably highinterest rates
B. Rushes to banks and other financial institutions for loan
C. Avoid National Banks but believe in the private ones
D. Never uses own savings for entrepreneurship and depends on Govt. loan

Q110) Which of the following shows the working of a self-help support network,as it is described in the passage?
A. A public high school offers courses in book-keeping and accounting as part of its open enrollment adult education

CATKing CONNECT | ASPIRE | TRANSFORM

program
B. The local government in a small city sets up a program that helps teen-agers find summerjobs
C. A neighborhood-based fraternal organization develops a program of on-the-job training for its members and their
friends
D. A community college offers country residents training programs that can lead to certification in a variety of
technical

Q111) According to the passage the sociological analysis contends that
A. Minority bustness ownership is a group-level phenomenon, in that it is largely dependent upon social-group
resources for its development
B. Minority business ownership is not a group-level phenomenon,in that it is largely dependent upon social-group
resources for its development
C. Minority business ownership is an individual phenomenon,in that it is not dependent upon social-group resources
for its development
D. Minority business ownership is an individual phenomenon,in that it is independent of social-group resources for its
development

Q112) Which of the following can be inferred from the passage about the Irish building and loan associations?
A. They were started by third- or fourth-generation immigrants
B. They originated as offshoots of church-related groups
C. They frequently helped Irish entrepreneurs to finance business not connected with construction
D. They contributed to the employment of many Irish construction workers

CATKing
CONNECT | ASPIRE | TRANSFORM

Q113) Based on the information in the passage, it would be LEAST likely for which of the following persons to be part of a self-help
network?
A. The entrepreneur's childhood friend
B. The entrepreneur's aunt
C. The entrepreneur's religious leader
D. The entrepreneur's banker

Q114) Which of the following statement is NOT correct as per the above passage?
A. A major function of self-help networks is financial support
B. Within the larger ethnic community, rotating credit associations have been used to raise capital
C. This analysis indicates that support networks play a critical role in starting and maintaining minority business
enterprises by providing owners with a range of assistance
D. When you need venture funding no one will give any money until you already have a marketable product; in other
words, funding comes just when you do not need it

Q115) According to the passage that traditional analyses of minority business would be LEAST likely to do which ofthe following?
A. Examine businesses primarily in their social contexts
B. Focus on current, rather than historical, examples of business enterprises
C. Focus on the maintenance of businesses, rather than means of starting them
D. Focus on the role of individual entrepreneurs in starting a business

Q116) A business where an individual is both the owner and conductor of the business affairs is called
A. Proprietorship Firms
B. Partnership Firms
C. Private Limited Company
D. None of the above

Q117) A recently registered enterprise started first time the business of online food delivery services using drones in its locality. This
type of business can be an example of
A. A new enterprise based on new business concept
B. An existing enterprise based on existing business concept
C. A New enterprise based on existing business concept
D. Existing Enterprise based on new business concept

Q118) Which of the following is not one of the traits of an entrepreneur?
A. Opportunity Exploration
B. Perseverance
C. External locus of control
D. Risk Taking

Q119) The executive summary of business plan should be prepared
A. Before writing the entire business plan
B. To describe the proposed business in detail
C. So that it is at least 10 pages in length
D. After you have written the entire business plan

Q120) Which of the following describes a mission statement of start up?
A. It describes the viability of the business
B. It provides direction and purpose for the start up
C. It should be written as the first step in developing a business plan
D. All of the above

Q121) At the early stage of start-up, entrepreneurs often focus on sales, but then discover that they need to equally focus on
A. Overtrading
B. Outsourcing
C. Managing Cash flow
D. Taking loan

Q122)_____grants the holder the right to exclude others from making, selling, using or offering for sale or importing the invention.
A. Trademark
B. Patent

CATKing
CONNECT | ASPIRE | TRANSFORM

C. Copy
D. Trade secret

Q123) Innovation management involves managing
A. People
B. Ideas
C. Information
D. All of the above

Q124) The ———————— plan shows whether the business is economically feasible or not.
A. Human Resource
B. Business
C. Economic
D. Operational

Q125) Which of the following is NOT included in the financial section of a business plan?
A. Projected income statements
B. Break-even point
C. Start-up costs
D. None of the above

ANSWERS
A1) Anuj takes 1 day to complete
Bharat takes 2 days
Chetan takes 4 days and Dhiraj takes 8 days to complete
option A chetan and Dhiraj together will take (4*8)/(4+8)= 8/3 days so A is correct.
Now calculating for all we get AB in 2/3 days AC in 4/5 days AD in 8/9 days BC in 8/6 days BD in 16/10 days
So we can say BD is 2nd slowest pair
Hence A and C are correct

CATKing
CONNECT | ASPIRE | TRANSFORM

A2) we have : 2435753228
Now here we have 5 odd digits and 5 even digits and total 10 places
so 5,5,3,3,7 will arrange in 5 places and 2,2,2,8,4 will arrange in 5 places
we get : total arrangements = (5!/3!)*(5!/2!*2!)
We get, $(5!)^2/3!(2!)^2$

A3) 543 in base 6 expressed in decimal form =5(36)+4(6)+3 =207
317 in base 8 expressed in decimal form = 3(64)+8+7 =207
So statement 1 is correct
Now 16 in base 2 = 10000
32 in base 2 = 100000
Therefore statement 2 is false
Hence C is the correct answer

A4) Probability that A releases a mobile = 0.7
Probability that mobile is a success given that it is released by A = 0.8
Probability that mobile is released by A and is success = 0.8*0.7 = 0.56
And probability that mobile is a success and released by B = 0.28
Total probability for success = 0.56+0.28 = 0.84
Now Probability that it is success and is released by A = 0.56/0.84 = 2/3

A5) a=3/2b
b=3c/4 and,
d=c/4
c=4d
Now substituting we get,
a= 3/2 * ¾ * 4d
a = 9/2d
a:d=9:2

A6) Let volume be 36 units
so X fills at 3 units per hour and Y empties at 2 units per hour
Now Tank was filled in 14 hrs so X filled 14*3 =42 units
Now therefore Y emptied 6 units
so it will empty 6 units in 3 hours
so Y will be closed at 11 am

A7) Let price of banana be x
so price of orange = 3x
and price of apple will be 6x
Price of 20 bananas , apples and oranges = 200 x (1)
Now f the price of an apple increases by 10%,
it becomes = 6.6x
so price of 20 apples = 132x
if price of an orange increases by 30% it becomes = 3.9x
so price of 20 oranges = 78x
if price of a banana increases by 20%
it becomes 1.2 x
so price of 20 bananas = 24x
Now total price of 20 bananas , apples and oranges =234x (2)
So Percentage change in price = (234x – 200x)/200x * 100 = 17%

CATKing
CONNECT | ASPIRE | TRANSFORM

A8) We have,
P$(R/100)^2$= 64
And,
P(1+$R/100)^2$-p= 704
Now dividing both we get,
$(R/100)^2$/1+ (R/$100)^2$-1 = 1/11
Solving we get R/100 = 5
Now substituting we get P = 64*25 = 1600

A9) We have formula:
F =I(1- k/$v)^n$
Here n =3 V =500 k =50
substituting we get
F/I = 729/1000
Therefore in percentage F = 72.9 percent

A10) Profit share = Investment * Time period
Now we get ratio of profit of A and B :
(50000*3 + 40000*9)/(60000*3 + 80000*6)

=17/22

A11) Number of electronics engineers initially = 2/3 * 252 = 168
So number of computer engineers initially = 252-168 =84
Now number of computer engineers recruited to make ratio 1:1 = 168-84 =84
Let average age of computer engineers be x
so total age will be 168x
Now average age of electronics engineers will be : x+2
So total age will be : (x+2) 168
Now as per given
Total age = 336(22)
Equating we get :
336(22) = 336(x+1)
we get x=21
so B and C are correct

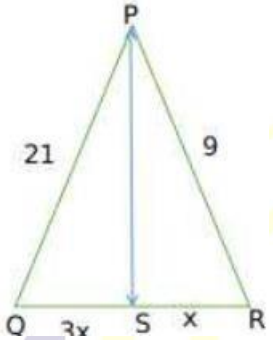

A12) we have:

Triangles PSR and PSQ are right triangles
so using Pythagoras theorem
we get
441 = PS^2+9x^2
Subtracting we get,
360= $8x^2$, x^2= 45
x= $3\sqrt{5}$
QR= 4x= $12\sqrt{5}$

A13) Let speed of Raj be v1 and speed of Rahul be v2
Now Rahul reaches 5 seconds before Raj and beats him by 50m
so Raj covers 50m in 5 seconds
so v1 = 10m/s
Now When Raj covers 950m Rahul covers 1000m (in the same time)
So we get, v1/v2 = 1000/950
V1= 200/19 = 10(10/19)m/s

A14) Let cost price be 1000 per Kg of rice
Now to make 25% profit at 1000
He will sell 800 gm of rice
Now C.P of 800 gm of rice = 800
Now he sold at 10% less than 1000 so S.P = 900
Therefore profit = (900-800)/800 * 100= 12.5%

CATKing
CONNECT | ASPIRE | TRANSFORM

A15) Let quadratic equation be x^2+bx+c=0
Now Sarika made a mistake in reading b , so she would have read c correctly
so c/1 = product of roots =192 (1)
Meera made a mistake in reading the constant term of the equation so she would have read b correctly
now sum of roots = -b/1 =-28 (2)
we get b =28 , c =192
so quadratic becomes
x^2+28x+92
we get (x+16)(x+12) =0
roots are -16 , -12

A16) In these type of questions
we go through the options :
Now when x=6 or -6 the value of y is 0
so let us put value of y=0 in all options and check which option satisfies x=6 and -6
Putting x=6 and y=0 in option A
we get |6+0|-|6-0| = 0
But RHS =6 so this option is discarded
Now putting in option B
|6-0|+|6+0| =12
But RHS is 10
so this option is also discarded .
Now option C we get
|6|-0 =6
so we can say graph can be of |x|-|y|=6
Now satisfying option D
we get |6+0|-|6-0|=0
So we can say 6,0 and -6,0 satisfies option D as well
Now you have to eliminate between C and D
If you observe |x+y|-|x-y|=0 will pass through origin
and the graph here is not passing through origin so you can eliminate option D
Therefore the graph will be |x|-|y|=6

A17) Let girls be x
Total employees will be 80+x
now total value of money will be same:
i.e Average of 1employee (Number of employees) will be equal to (Average of boys)* Number of boys +(Average of girls)*Number of
girls
we get 48000(80+x) = 50,000(80)+40,000(x)
48(80+x) = 50(80) +40x
we get 8x =160
x=20

A18) Curved Surface area of roller = 2πrh
Cost = Area covered* cost per meter square
so we get total cost = 2* 22/7 * 7/20 * 4 * 4 * 2000
=Rs 70,400

CATKing
CONNECT | ASPIRE | TRANSFORM

A19) Total Angle for USA and Japan = 54+45 =99
Total angle for Australia and Japan = 18+27 =45
Since total is same
so ratio of total exports of USA and Japan to the total exports of Australia and France will be 99:45 = 11:5

A20) Total countries = 10
So average angle will be 360/10 = 36
Now therefore countries subtending angle>35 are 5 .

A21) Angle exceeds by 45-18 =27
so value will be (27/360)* 144000 = 10,800 billion$

A22) Total angle of USA and France =81
Total angle of Japan, China, Russia and Hongkong =122.4
Now therefore total exports of USA and France as a percentage of the total exports of Japan, China, Russia and Hongkong
= (81/122.4) * 100 = 66.1674

A23) let x+y = 4
So, the expression 3(x+6)(x+12)/2(x+4) equals 3(y+8)(y+8)/2y
This equals 3/2 * (y+16/y+10)
The minimum value of y+16/y is 8 when y equals 4
So, the minimum value of the expression is 3/2*18 = 27

A24) The question appeared in CMAT 2021 Slot 2 and the question is incorrect. Marks were awarded to students.

A25) The series is an infinite Geometric progression with first term as $2\sqrt{2}$ and common ratio $\sqrt{2/3}$
Now we know that sum of an infinite geometric progression =a/1-r where r is the common ratio and a is first term
so we get sum = $2\sqrt{2}/1-\sqrt{2/3}$
= $2\sqrt{6}/\sqrt{3}-\sqrt{2}$
Rationalizing the denominator
we get: $2\sqrt{6}(\sqrt{3}+\sqrt{2})/3-2$
$=2\sqrt{6}(\sqrt{3}+\sqrt{2})$

A26) First letter is coded with the 2nd to the right of it in alphabet series
2nd letter is coded with immediate previous letter
3rd letter with immediate previous letter
4th letter is coded with 2nd to the right of it in alphabet series
so KLMN will be coded as MKLP

A27) P$Q means P is the father of Q
Now Q#R will mean Q is mother of R
So we can say R's mother's father is P
So R is either Granddaughter or Grandson of P
Now R@S means R is brother of S so R is a male so R is grandson of P

A28) Take 1st letter of all terms we get a series
F,I,L,O,R we get next as U
Taking 2nd letter of all terms we again get a series with a pattern :
A,C,E,G,I so next will be L
so we get answer as ULS

A29) We have The slip fielder can catch a ball, only if the batsman is brought to the front foot and he tries to hit the ball
Now going through options
A cannot be inferred
option can be termed as negation of statement and can be inferred

A30) A chick is young chicken so we get piglet which is a young pig

A31) 210-195 =15 ; 195-175 =20 ; 175-150 =25 ; 150-120 =30
so we get next number as 120-35 =85

A32) From A and C we get
UT_____ PQR
Now combining all we get :
UTSVWPQR
So neighbours of W are P and V

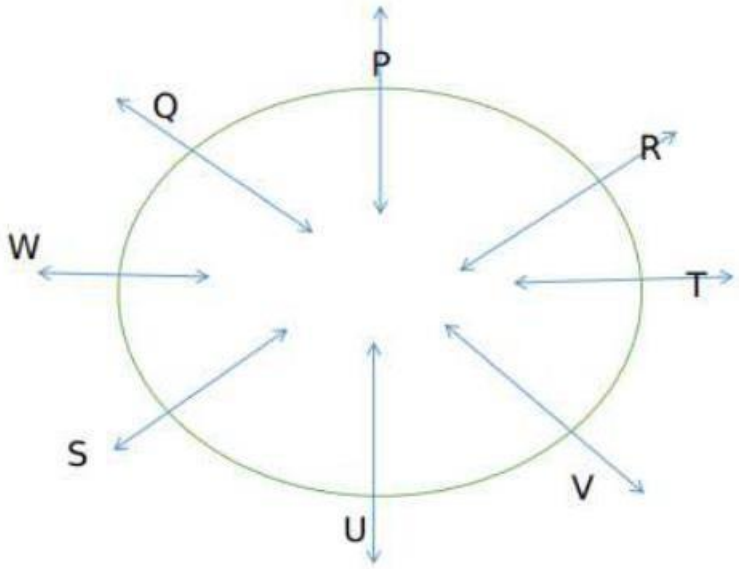

A33) We get the arrangement as:

U and T are adjacent to V

A34) Now 5671-2835 =2836
8505-5671 =2834
Now 11344-8505=2839
Now the difference should have been 2832 so we can say 11344 is the wrong term or it do not belong the group

A35) 7:77
7(7+4) =77
similarly we get 14(14+4) = 252

A36) I alone will not give us the answer
similarly using 2 we get Pages on Monday + Pages on Tuesday = 300
Combining both we can get pages read on Monday = 300-30 = 270
So D is the correct answer.

A37) The number in missing term should be 4
The alphabets in 1st term are BCD then DEF so next will be FGH
Now the pattern is B2CD ,DE3F,FGH4

A38) First we have to reverse the word RESERVE
We get E V R E S E R
Now E+2 =G , V+2 =X ,R+2 =T ,E+2 =G,S+2 =U, E+2 =G , R+2 =T
Similarly for PRESENT
we will get code as VPGUGTR

A39) REPTILE is a 7-letter word and we have 7^2=49
Similarly snake is a 5 letter word and we have 5^2=25
Therefore CROCODILE will be 9^2=81

A40) We observe that :
Step II+5 = Step III and Step III-2 =StepIV
Step IV -3 = Step II
Now therefore Step II for 159 = 156
Now Input is k then step 1 is k^2 and step II is k^2+k
We get k^2+k =156
k=12
so input is 12

A41) The digits at odd places are getting double than the previous odd digit
so we get 7,14,28 , 56
so 56 is the answer.

CATKing
CONNECT | ASPIRE | TRANSFORM

A42) If I drive a car, then it is a BMW or a Skoda.
From this statement all the given statements can be concluded
Hence the correct answer is all of the above

A43) The letters in the first half and last half of the code are separately reversed to obtain the word.
So we get INVERTIBRATE as answer

A44) Step IV we have 9, 75, 113, 213, 33, 5
Now step II+5 = Step III and Step III-2 =StepIV
So we get Step II Step IV -3
Now so Step II =6,72,110,210,30,2
Now Input is k then step 1 is k^2 and step 2 is k^2+k
so equating k^2+k with numbers we get input as :
2,8,10,14,5,1

A45) S is lighter than only Q so we can say S is 2nd heaviest and Q is heaviest
P is heavier than 3 persons so P is the third heaviest

we get Q>S>P
Now T>R as per 1 and R is not the lightest so U is the lightest
we get Q>S>P>T>R>U
so T and S are lighter and heavier than P respectively.

A46) It says "Whenever I go shopping. I end up spending more'
this is of the form x implies y
so taking negation we get negation y implies negation x
so we get I did not spend more, means I did not go for shopping
Hence option C is the correct answer.

A47) BCG is codes as EFJ
Each alphabet corresponds to the third alphabet to ts right
so FALSE will be coded as IDOVH

A48) When a notice is displayed, it is assumed that people will read and follow the content so I is implicit
And as notice threatens any trespassers to be prosecuted so II is implicit
Hence C is the correct answer.

A49) Unless I score well, I will not get selected
This means If I am selected it means I scored well and if I did not score well I will not be selected
Hence both 2 and 3 can be inferred

A50) Input is 6, 2, 14, 17, 8, 13
Step I will be 36,4,196,289,64,169
Now step II = Input ^2+Input
we get Step II = 42,6,210,306,72,182
Now Step III = Step II +3
We get Step III = 45,9,213,309,75,185
Now the fifth number from the left end in step III of the following input =7

A51) According to the given passage, the company of some people is a relaxing experience, they are a valuable and enriching presence in any
society. Therefore, answer is option B.

A52) In the paragraph, the author mentions, "
When we compliment others for being considerate, we are actually acknowledging their emotional intelligence. The company of such people is a relaxing experience"
Hence, the answer is option C.

A53) As either my uncle or my aunt is a singular subject, 'is' will be used.
Answer is option A.

A54) its' is a pronoun when something belongs to someone or connected with a thing. In this question, 'its' is a appropriate word.
Answer is option A

CATKing CONNECT | ASPIRE | TRANSFORM

A55) Out of all the four options, option B has the aptest use of the word 'diffuse'. 'Diffuse' in this option is used to describe the spread(or
distribution) of power

A56) Option B is incorrect as we cannot use the plural form after an article. The correct sentence should be ' The student uses a lot of inks.'
Option C is incorrect as we use the article 'an' before ink. Ink is a vowel-sounding noun, and the article 'an' is used before ink.
Option D is incorrect as ink is an uncountable subject; instead of have, 'has' should be used. The correct sentence should be 'Has your
ink finished?'.
Option A is grammatically correct.
Answer is option A.

A57) The given sentence means that Raghav completed reading the whole novel in one day. Only option C means exactly the given sentence. Question is given in active voice, and option C is in a passive voice, not changing the
meaning.
Answer is option C.

A58) This sentence is in past perfect continuous form, this refers to an event which started in past continued up until another time in the
past.
Answer is option A

A59) Plural of compound word 'brother-in-law' is 'brothers-in-law'
Answer is option D

A60) The word 'in' is used with reference to a particular place or area, 'with' is used for a company or in the presence of someone) and 'within'
is used with respect to any time boundary.
In the given question, it is asked with reference to time intervals; therefore, 'at' is the most appropriate word to fill the blank.
Answer is option C

A61) Option A: It contradicts the point mentioned in the passage.
Option C: Communist governments are not mentioned in the passage.
Option D: Law and order is not the central idea of the passage.
Option B:
"As long as the country is secure and there is reasonable development, no one is bothered about the leaders and the
policies" From this, we can infer option B.
Hence, the answer is option B.

A62) In the second paragraph of the passage, the author mentions,
"while a decrease in dopamine leads to Parkinson's disease and its
increase causes schizophrenia, a mental disorder."
Hence, the answer is option D

A63) Consider the last line of the first paragraph:
"These substances were born because of the synthesis of other smaller molecules."

CATKing CONNECT | ASPIRE | TRANSFORM

From this context, we can infer that 'synthesis' means "mixing/combining". Among the option, Fusion and Union are the candidates.
Fusion is a better alternative than Union in this context.
Hence, the answer is option B

A64) In the second paragraph, the author mentions,
"a chemical substance called phenyl ethylene which acts like an amphetamine to increase mental alertness and physical energy."
In the context of the line, mental alertness means the ability to concentrate.
Among the options, option A is the best choice.

A65) once in a blue moon is used for situations which happen rarely.
Answer is option B.

A66) Apprise" means "to inform/tell".
Among the options, option D is the most suitable use of the given word.

A67) Option is incorrect as the given sentence is talking about something in the past. Among the remaining options, option C is the most
appropriate one.
Answer is option C.

A68) poring - reading, studying
For the given question, poring is the most appropriate answer among the given options.
Answer is option C.

A69) In this question, the subject is singular (the British government). Therefore, we cannot use plural verbs or pronouns and options A and B
are incorrect. 'our' is used when something belongs to two parties. In this context, our cannot be used.
Answer is option D.

CATKing
CONNECT | ASPIRE | TRANSFORM

A70) Considering the context of the given sentence, past is the most suitable word.
Answer is option B.

A71) a pain in the neck - someone/something that is very annoying
a flash in the pan - impressive beginning but failed at the end
the last laugh - satisfaction of success after long time
a slap in the face – rejection
Among the given options, 'a pain in the neck' is the most appropriate one.
Answer is option A

A72) distinct - noticeable; that certainly exists
According to the meaning, distinct is the most appropriate word to fill the blank.
Answer is option B

A73) Since preposition is used to refer to the point of time and for is used to refer to duration of time.
Options A, B and D are incorrect as we cannot use since with reference to the duration of time.
Answer is option C.

A74) cast a spell - enchant someone with a magic spell
Answer is option C.

A75) at the stroke of midnight' is the phrase used to refer exactly a particular time.
Answer is option A.

A76) D

A77) A

A78) C

A79) A

A80) D

A81) B

A82) D

A83) B

A84) A

A85) A

A86) D

A87) C

A88) B

A89) A

A90) D

A91) C

A92) B

A93) C

A94) B

A95) B

A96) B

A97) B

CATKing
CONNECT | ASPIRE | TRANSFORM

A98) E

A99) C

A100) A

A101) B

A102) D

A103) C

A104) A

A105) C

A106) D

A107) D

A108) C

A109) A

A110) C

A111) A

A112) D

A113) D

A114) A

A115) A

A116) A

A117) C

A118) D

A119) D

A120) B

A121) C

A122) B

A123) D

CATKing
CONNECT | ASPIRE | TRANSFORM

A124) B

A125) D

CATKing
CONNECT | ASPIRE | TRANSFORM